Hello! Thank you for downloading the FREE version of Number Bonds Activity Sheets. We use the sheets in variety of ways. Instructions are already included but for further information and ideas on how we use it, please visit www.pinayhomeschooler.com.

This file contains the following activities:

- Presentation of Number Bonds in number combination (1 to 5)
- Presentation of Number Bonds with pictures (3 to 5)
- Activity sheets for the number combination with one number missing (3 to 5)
- Number Bond Worksheets with pictures (3 to 5)

Please note that this file should NOT be shared through email and file sharing sites. If someone wishes to have a copy kindly direct them to my shop or blog. All images used are purchased and used with license.

Hope you like it. Thank you!

PS> If by chance you spot an error on the file, including typo error and incorrect facts, please let me know so I can fix it as soon as possible. Email me at **pinayhomeschooler@gmail.com**

Best regards,
Jae of Pinay Homeschooler
Site: www.pinayhomeschooler.com
Sellfy: https://sellfy.com/pinayhomeschooler
Scribd: www.scribd.com/ms_jae

© The Pinay Homeschooler 2014

Making Number Bonds

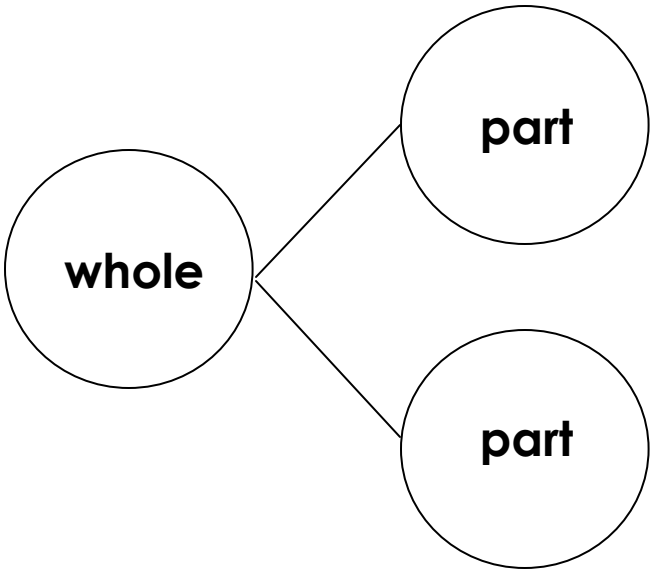

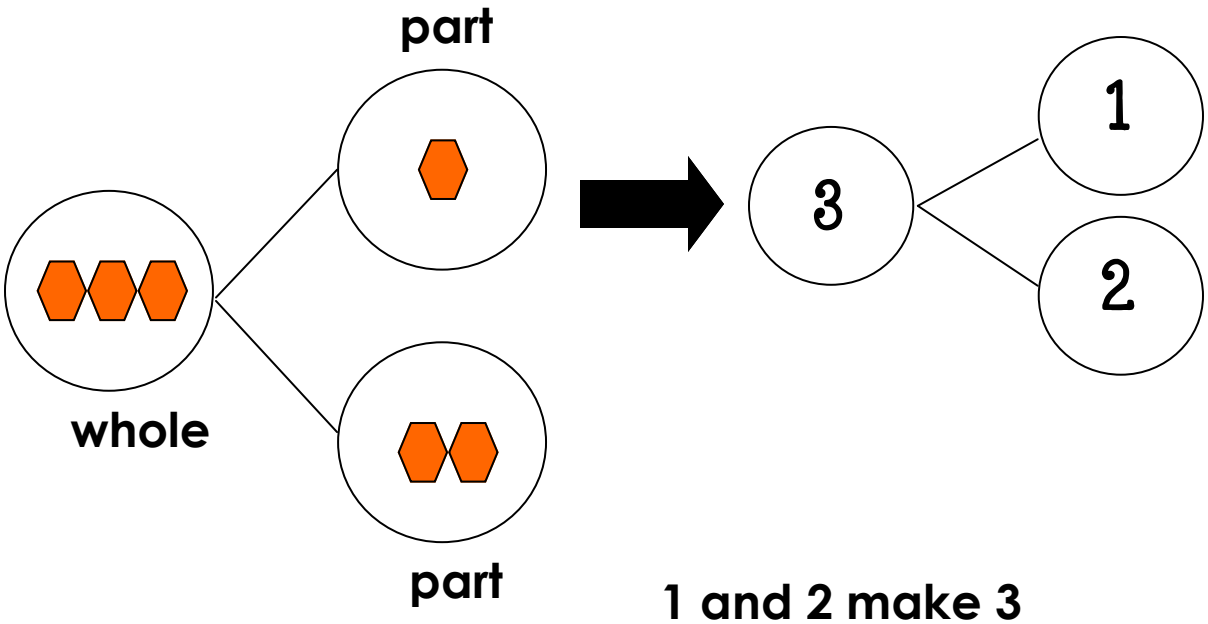

1 and 2 make 3
This is a **Number Bond**

© The Pinay Homeschooler 2014

Story of 1

1 and 0 make 1

© The Pinay Homeschooler 2014

Story of 2

2 and 0 make 2

1 and 1 make 2

© The Pinay Homeschooler 2014

Story of 3

3	and	0	make	3
2	and	1	make	3
1	and	2	make	3

© The Pinay Homeschooler 2014

Story of 4

4	and	0	make	4
3	and	1	make	4
2	and	2	make	4
1	and	3	make	4

© The Pinay Homeschooler 2014

Story of 5

5	and	0	make	5
4	and	1	make	5
3	and	2	make	5
2	and	3	make	5
1	and	4	make	5

© The Pinay Homeschooler 2014

EXAMPLE of NUMBER BONDS:

The following pages shows example of Number Bonds.
Look at the images. How many are shaded and how many are not?

© The Pinay Homeschooler

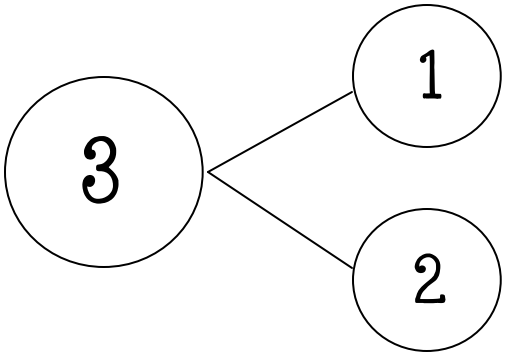

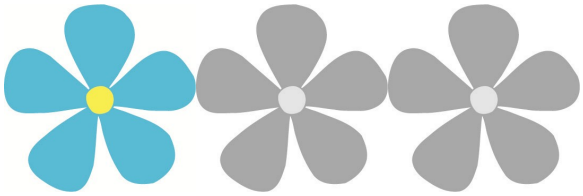

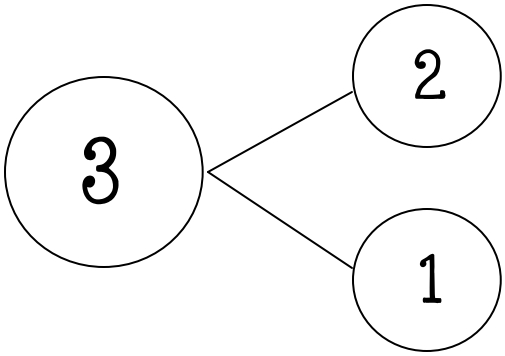

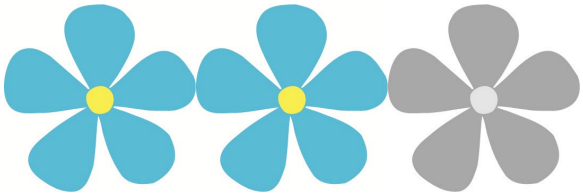

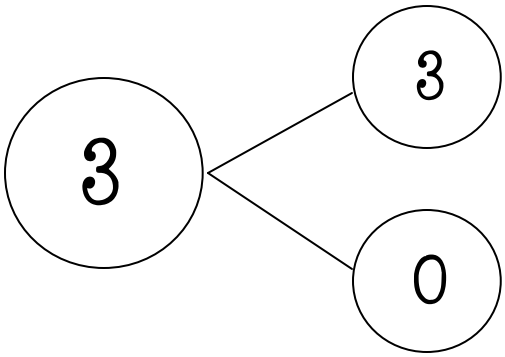

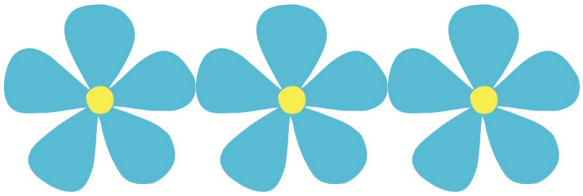

© The Pinay Homeschooler

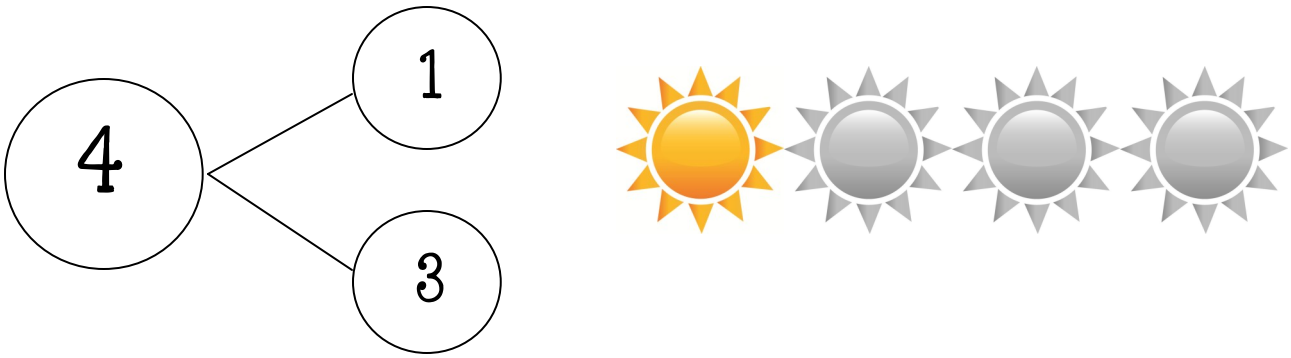

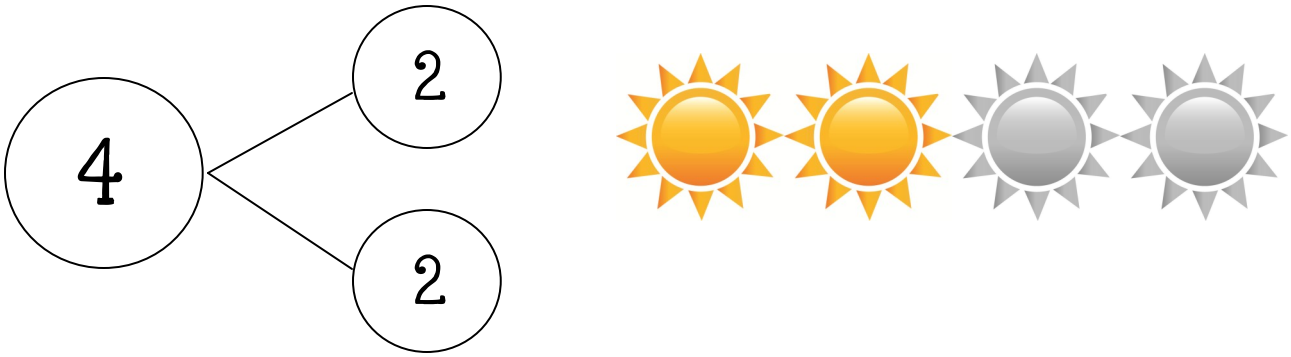

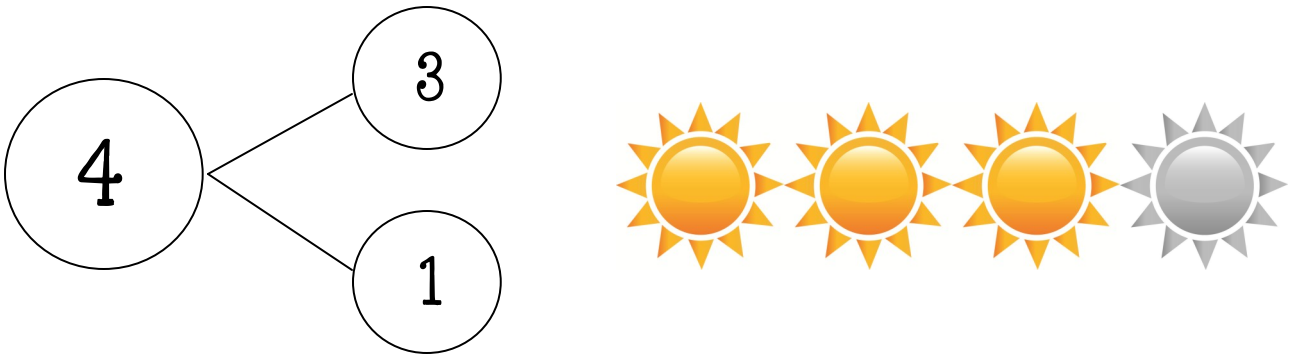

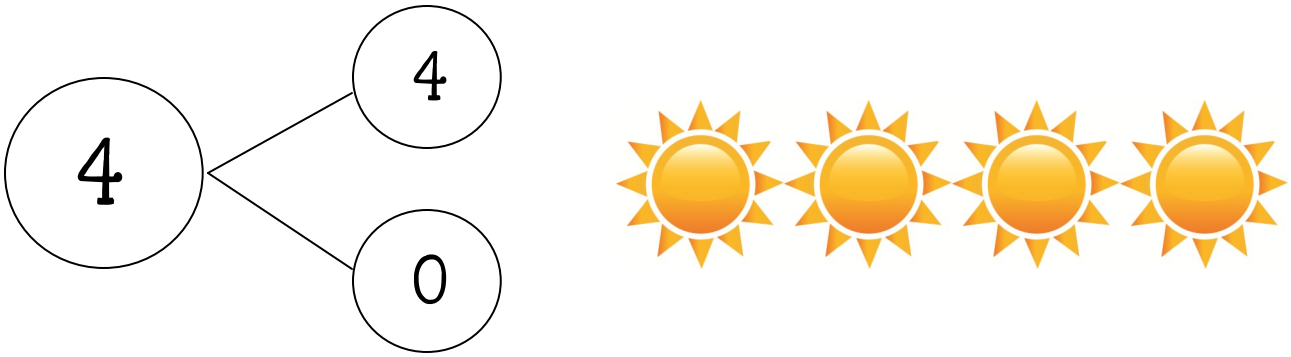

© The Pinay Homeschooler

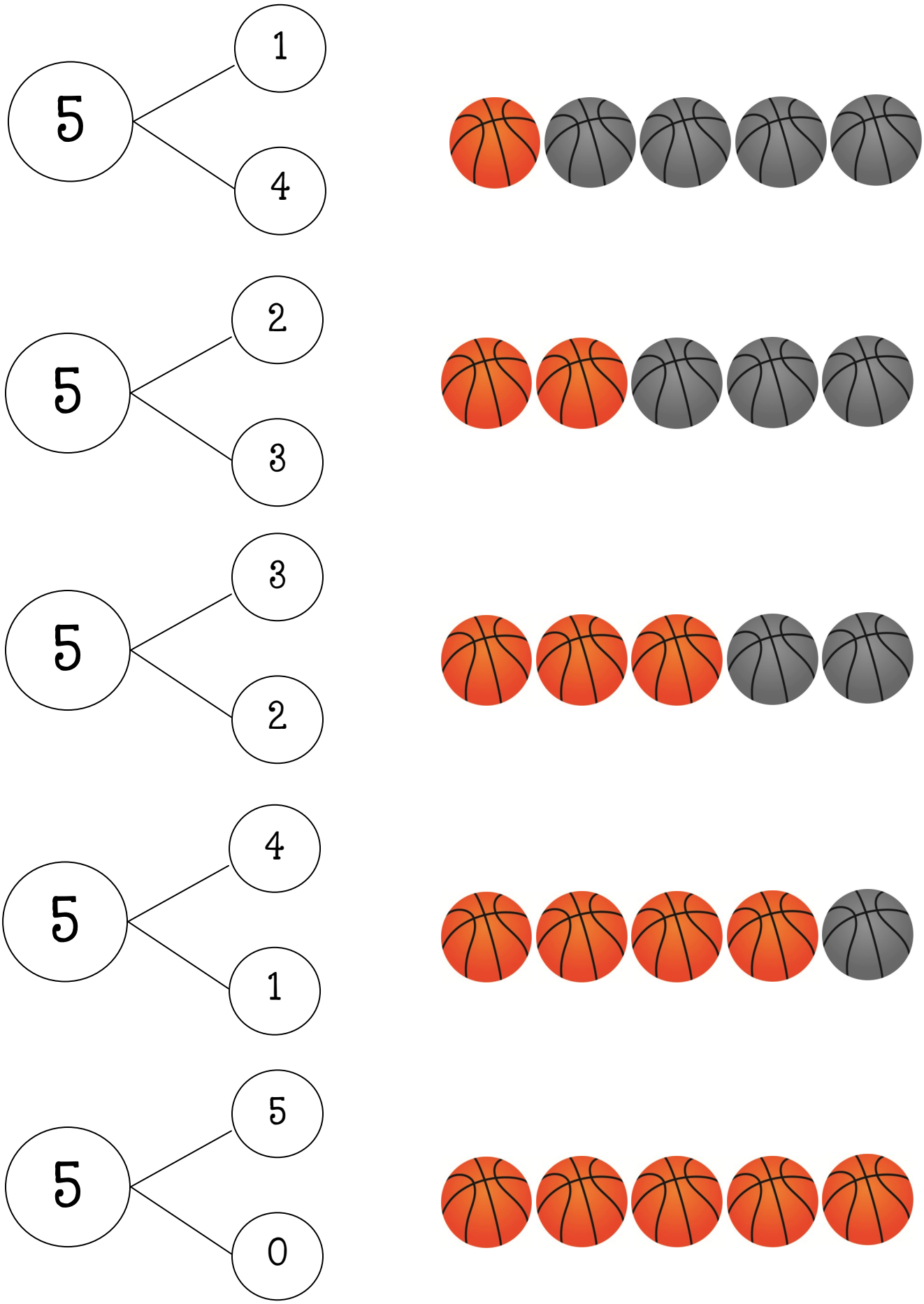

© The Pinay Homeschooler

Story of 3

Fill in the blanks.

3 and _____ make 3

2 and _____ make 3

1 and _____ make 3

© The Pinay Homeschooler 2014

Story of 4

Fill in the blanks.

4 and _____ make 4

3 and _____ make 4

2 and _____ make 4

1 and _____ make 4

© The Pinay Homeschooler 2014

Story of 5

Fill in the blanks.

5 and _____ make 5

4 and _____ make 5

3 and _____ make 5

2 and _____ make 5

1 and _____ make 5

© The Pinay Homeschooler 2014

Number Bond: 3

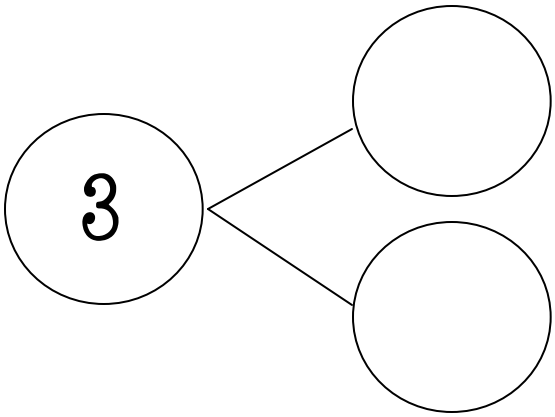

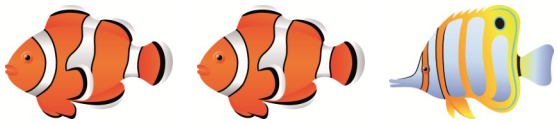

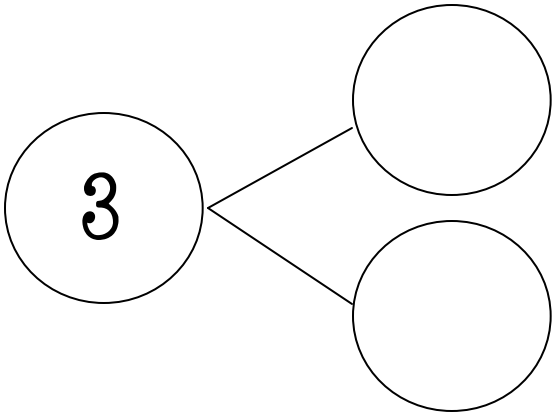

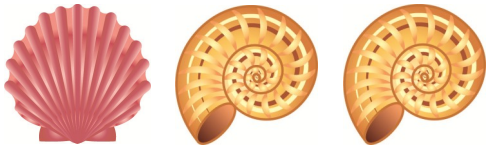

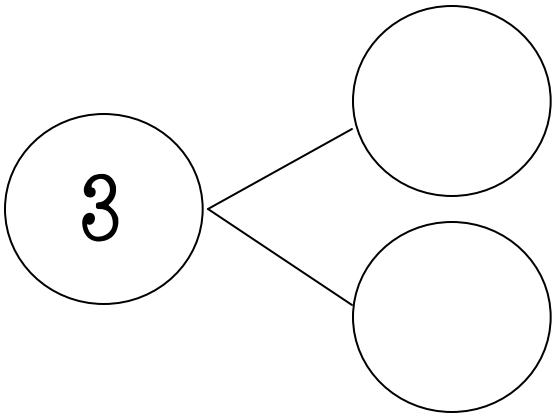

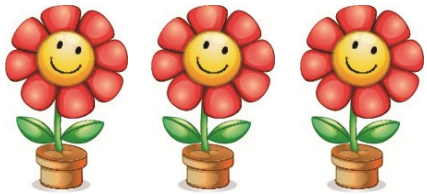

(Complete the Number Bonds. Use the pictures as guides.)

© The Pinay Homeschooler

Number Bond: 4

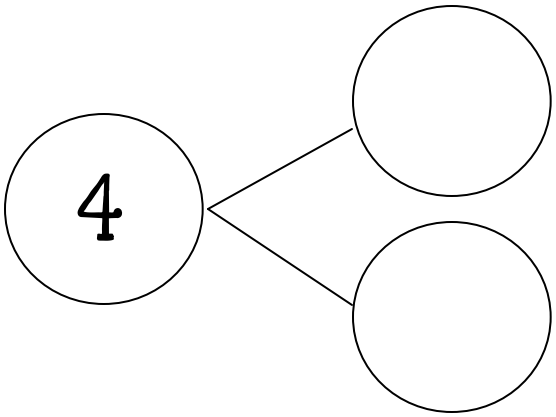

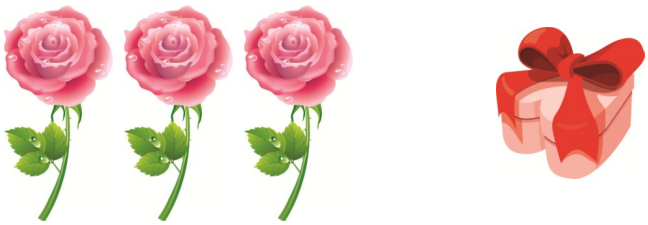

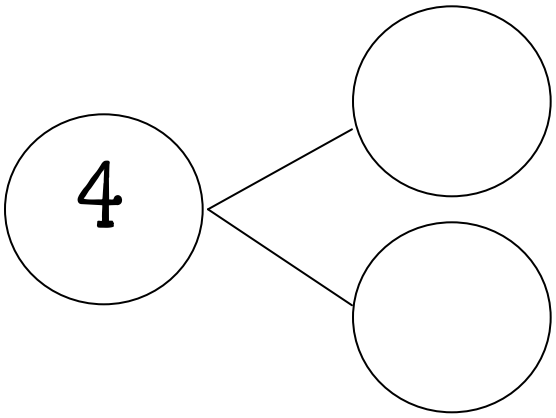

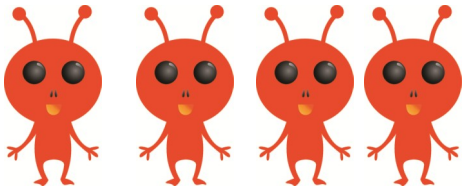

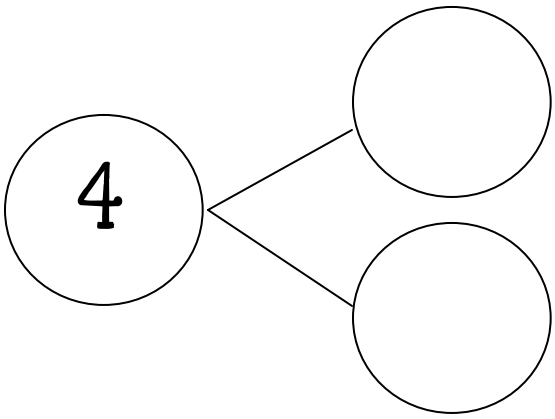

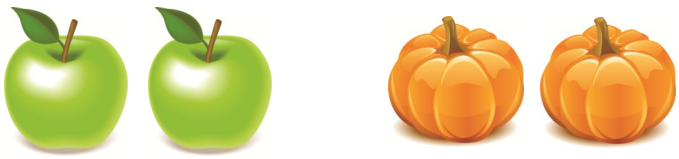

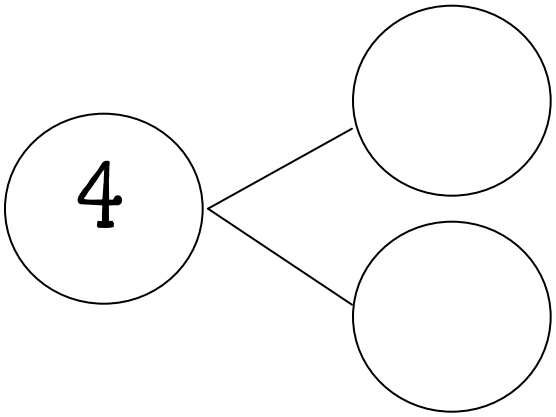

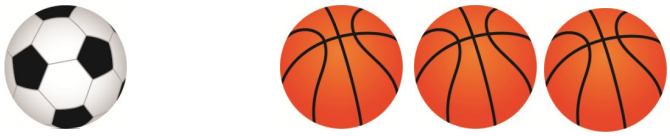

(Complete the Number Bonds. Use the pictures as guides.)

© The Pinay Homeschooler

Number Bond: 5

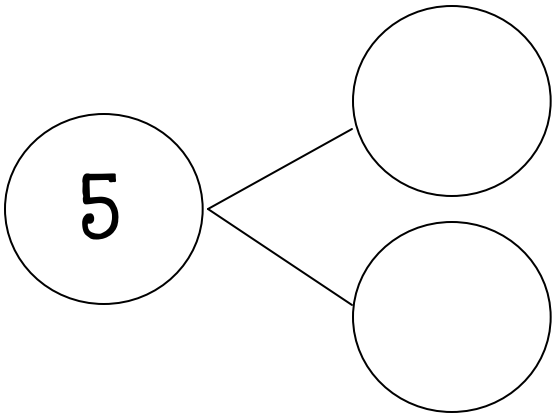

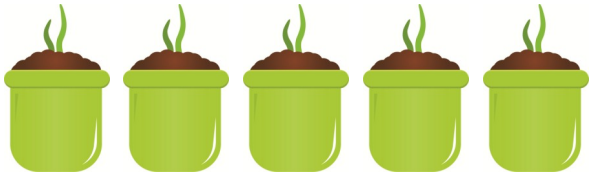

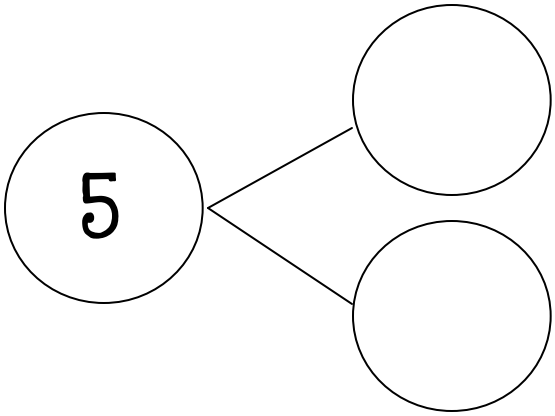

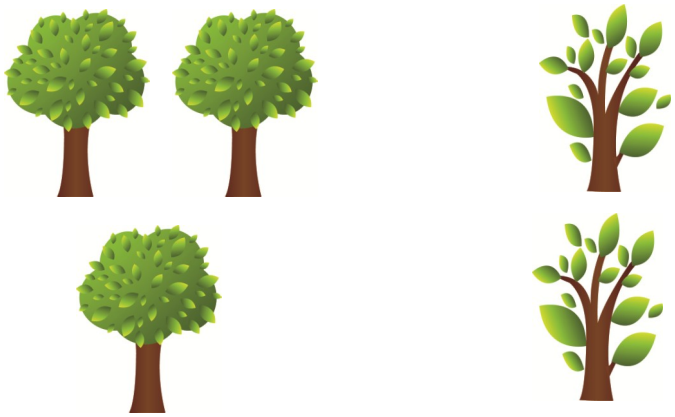

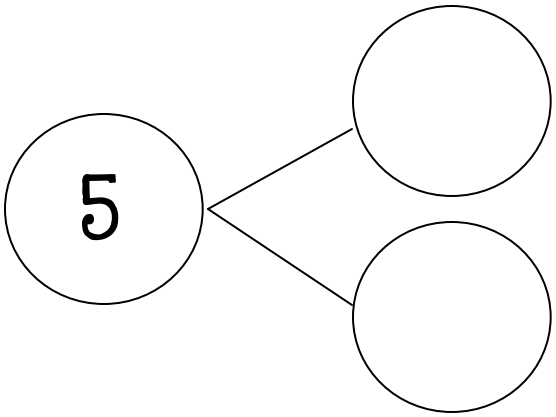

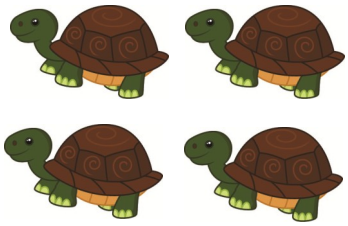

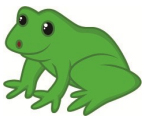

(Complete the Number Bonds. Use the pictures as guides.)

© The Pinay Homeschooler

Number Bond: 5

(Complete the Number Bonds. Use the pictures as guides.)

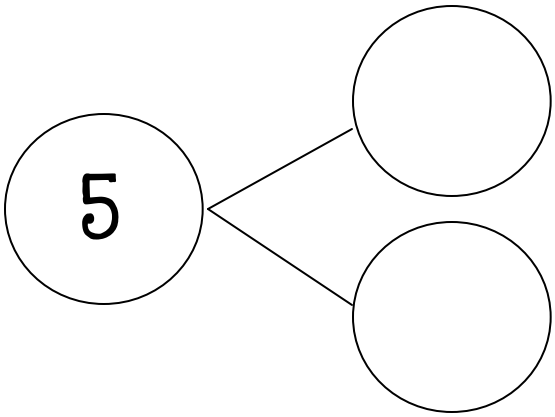

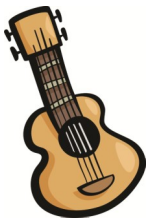

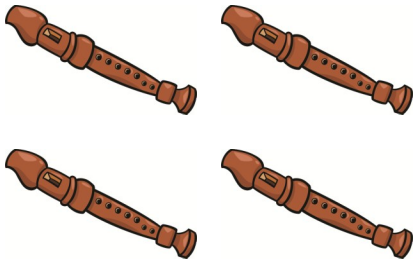

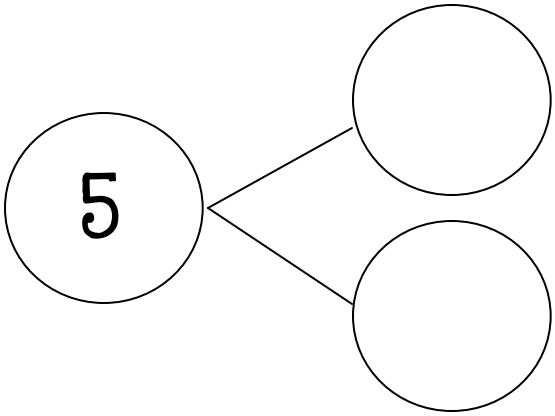

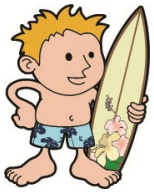

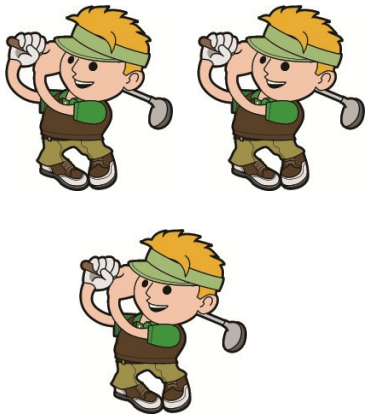

© The Pinay Homeschooler